1.

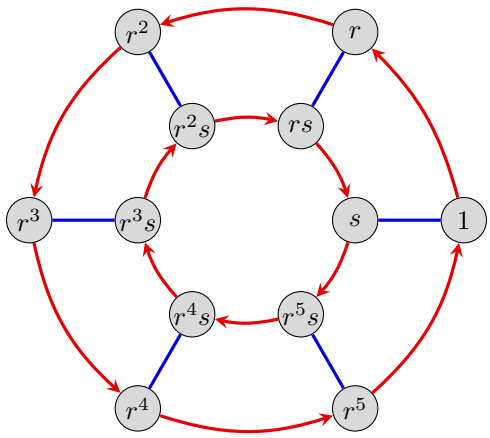

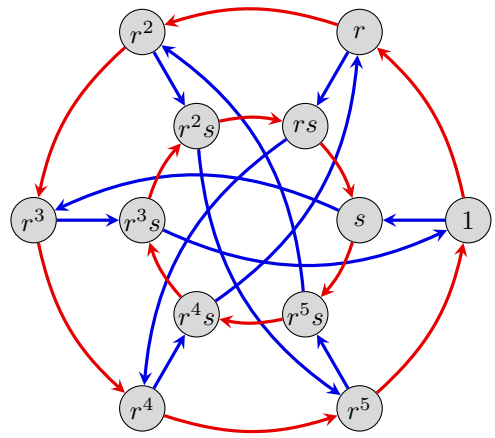

In both the dihedral group $G = D_6$ and dicyclic group $G = \mathrm{Dic}_6$, whose Cayley diagrams are shown below, the subgroups $\langle r^3 \rangle$ and $\langle r^2 \rangle$ are normal. For both, construct a Cayley table for the quotients $G/\langle r^2 \rangle$ and $G/\langle r^3 \rangle$, and determine what these are isomorphic to.

2. Let H be a subgroup of G.

   (a) Show that if G is abelian, then H and G/H are abelian.

   (b) Show that if $G/Z(G)$ is cyclic, then G is abelian.

   (c) What cyclic groups can arise as a quotient $G/Z(G)$? Justify your answer.

3. Let X be a subset of a group G. The *centralizer* of X, denoted $C_G(X)$, is the set of all elements that commute with everything in X:

$$C_G(X) = \big\{ g \in G \mid gx = xg,\ \forall x \in X \big\}.$$

   If $X = \{x\}$, then we denote the centralizer as $C_G(x)$. You may use the fact, without proof, that $|G| = |\,\mathrm{cl}_G(x)| \cdot |C_G(x)|$ for all $x \in G$.

   (a) Show that $C_G(X)$ is a subgroup of G.

   (b) If H is a subgroup of G, show that $C_G(H) \trianglelefteq N_G(H)$.

   (c) For Q_8 and D_6, compute the centralizers of each element $x \in G$, as well as $N_G(\langle x \rangle)$. The partition of these groups by conjugacy classes is shown below.

1	i	j	k
-1	$-i$	$-j$	$-k$

1	r	r^2	f	r^2f	r^4f
r^3	r^5	r^4	rf	r^3f	r^5f

   (d)

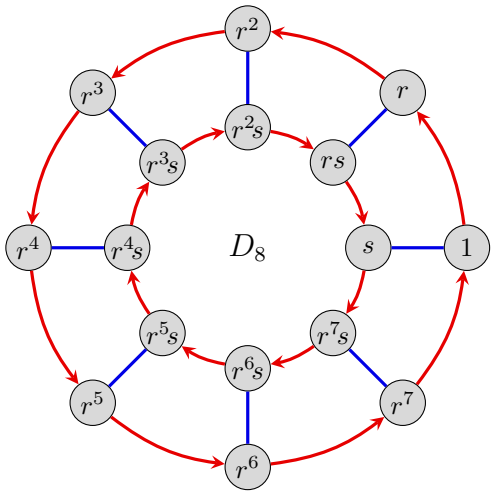

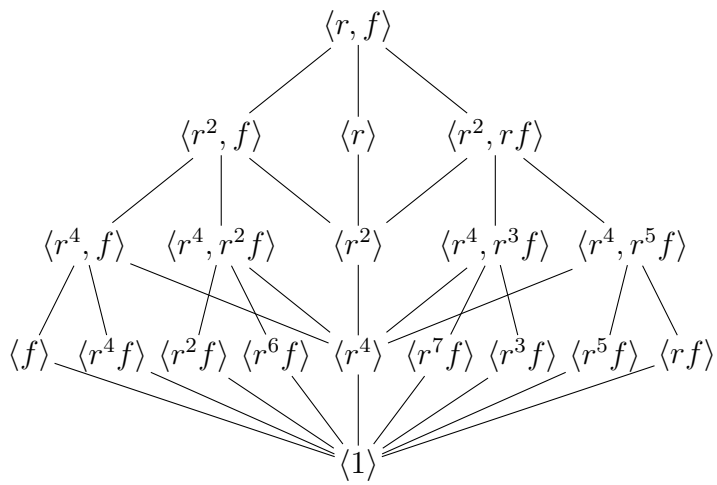

Partition the elements of the groups D_5 and D_8 by conjugacy classes, and arrange them in a table, as above. Then repeat the previous part for these groups. The Cayley diagram and subgroup lattice for D_8 is shown below, for convenience.

4. Recall that two elements in S_n are conjugate if and only if they have the same cycle type.

   (a) Determine how many elements there are of each cycle type in S_4, and in S_5. Note that the sum of your answers should add up to $|S_4| = 4! = 24$ and $|S_5| = 5! = 120$, respectively.

   (b) Partition the elements of S_4 by conjugacy class.

   (c) Compute the centralizers of e, (12), (123), (1234), and $(12)(34)$ in S_4.

   (d) Partition the elements of A_4 by conjugacy class. Then pick one element from each class, and find its centralizer. [*Hint:* two-thirds of the elements in A_4 are 3-cycles, so they cannot all be in the same conjugacy class.]

   (e) Find the centralizer of each of the elements e, (12), (123), (1234), (12345), $(12)(34)$, and $(123)(45)$ in S_5.