1.

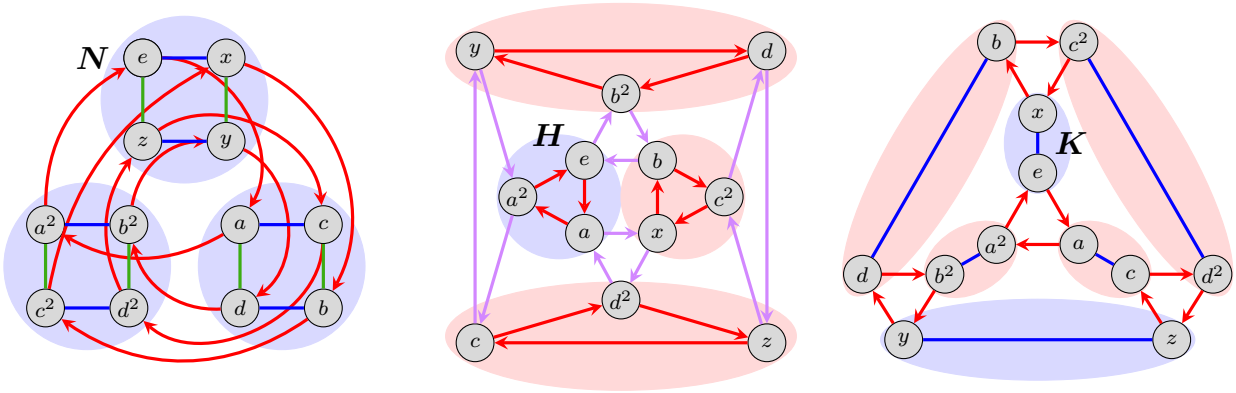

Below are three Cayley graphs of A_4, each highlighting the left cosets of a different subgroup. We can take $a = (123)$, $b = (134)$, $x = (12)(34)$, and $z = (13)(24)$.

   (a) For each subgroup shown above, partition A_4 into its right cosets. Write them as subsets of A_4, consisting of permutations in cycle notation. Also, highlight them by colors on a fresh copy of the Cayley graphs.

   (b) For each left coset gH, illustrate the construction of the conjugate subgroup gHg^{-1} on a fresh copy of the Cayley graph. Repeat this for N and K.

2. Show that $A \times \{1_B\}$ is a normal subgroup of $A \times B$, where 1_B is the identity element of B. That is, show first that it is a subgroup, and then that it is normal.

3. Let G be a group, not necessarily finite, and $H \leq G$.

   (a) Show that the subgroup
$$N := \bigcap_{x \in G} xHx^{-1}$$
   is normal in G.

   (b) Show that *every* normal subgroup $K \trianglelefteq G$ contained in H is contained in N. In other words, N is the *largest normal subgroup* of G contained in H.

4.

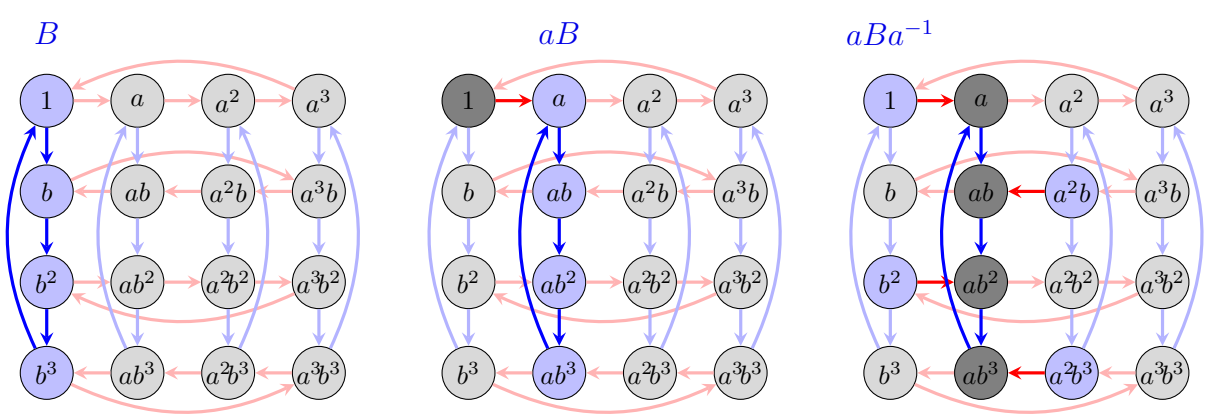

Shown below is a Cayley graph for $G = C_4 \rtimes C_4 = \langle a, b \rangle$, and the construction of the conjugate subgroup aBa^{-1}, where $B = \langle b \rangle$.

(a) For both order-4 subgroups, $\langle ab \rangle$ and $\langle a^2, b^2 \rangle$, illustrate the construction of its conjugate subgroups on the Cayley graph, in the same 3-step process that was done above for $B = \langle b \rangle$. Carry this out for each of its three distinct left cosets (excluding the subgroup itself).

(b)

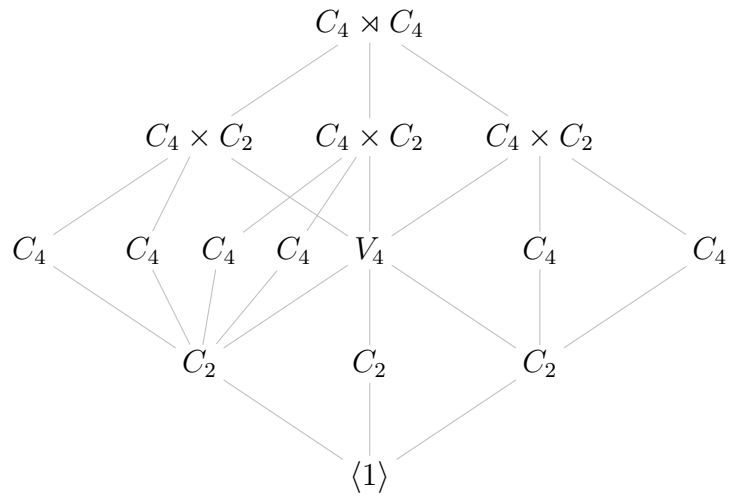

The subgroup lattice of $G = \langle a, b \rangle$ is shown below. Redraw this with the subgroups written by generator(s). Then partition the subgroups into conjugacy classes, and fully justify your answer.

(c) Without computing left or right cosets, i.e., only from the knowledge of conjugacy classes, find the normalizer of each subgroup. Justify your answer.

(d) Construct a (labeled) cycle graph. Which subgroup is the center, $Z(G)$, and why?

(e)

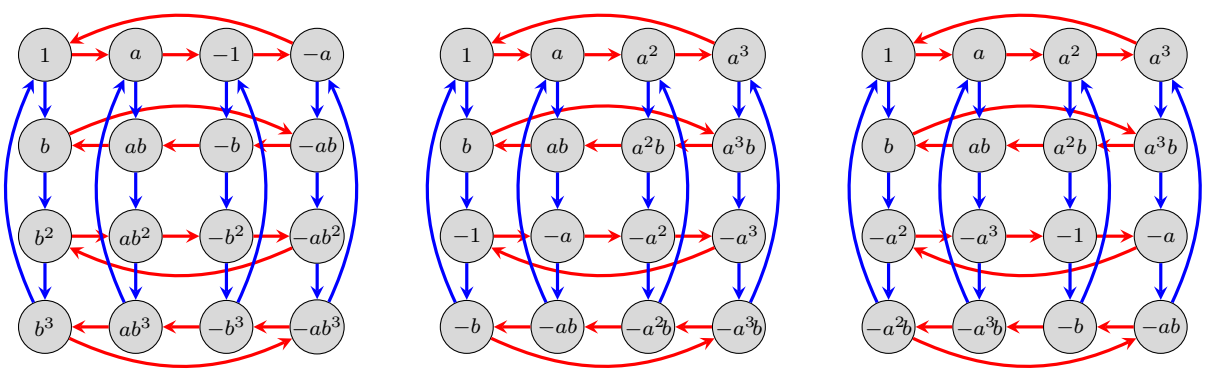

Shown below are three copies of the Cayley graph for G, each with a peculiar labeling of the nodes. In each graph, a pair of nodes that differ by a sign represent a left coset of one of the three order-2 subgroups, all of which are normal.

For each graph, construct a Cayley table and Cayley graph consisting of these eight "cosets". Determine what the resulting *quotient group* is isomorphic to, and describe where that subgroup lattice appears, hiding in the lattice for G.

5. Let H be a subgroup of G. Given two fixed elements $a, b \in G$, define the sets

$$aHbH = \{ah_1bh_2 \mid h_1, h_2 \in H\} \qquad \text{and} \qquad abH = \{abh \mid h \in H\}.$$

Show that if $H \trianglelefteq G$, then $aHbH = abH$.